Fractions

What fraction of each figure is shaded?
Fill in each box with the missing numerator.

e 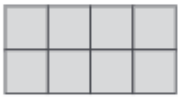 $\frac{\square}{8}$

c 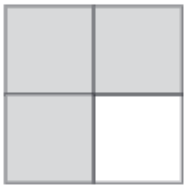 $\frac{\square}{4}$

r 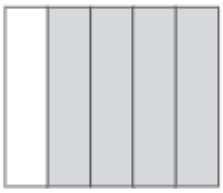 $\frac{\square}{5}$

a 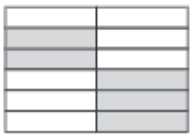 $\frac{\square}{12}$

s 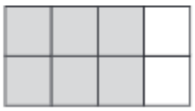 $\frac{\square}{8}$

u 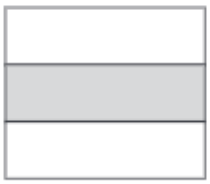 $\frac{\square}{3}$

q 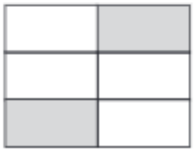 $\frac{\square}{6}$

k 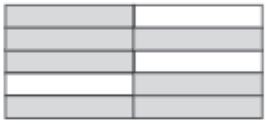 $\frac{\square}{10}$

Match the letters with the answers to solve the riddle.

Put three ducks in a box. What do you have?

A box of _____ _____ _____ _____ _____ _____ _____ _____

(2) (1) (5) (3) (7) (8) (4) (6)

Write the fraction that describes the shaded part of each whole.

1. 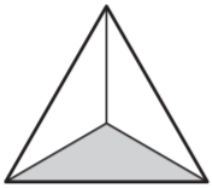 _____

2. 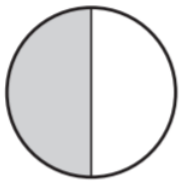 _____

3. 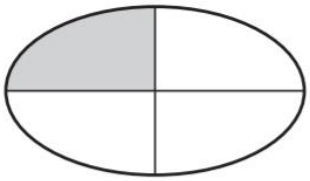 _____

4. 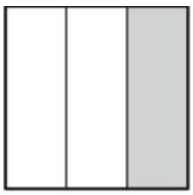 _____

5.

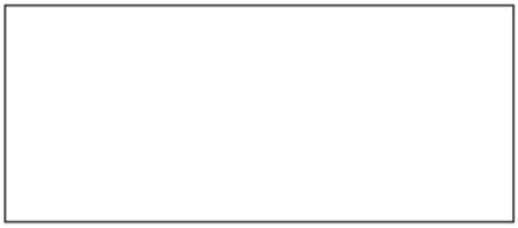

Divide the rectangle below into 2, 3, or 4 equal parts. Shade one or more parts to make a fraction. Then, fill in the blank.

My fraction is _____.

Match each fraction to its picture.

1. $\frac{1}{2}$ •
2. $\frac{1}{5}$ •
3. $\frac{1}{3}$ •
4. $\frac{1}{4}$ •
5. $\frac{1}{7}$ •

• 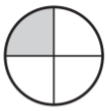

• 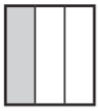

• 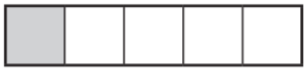

• 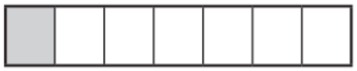

• 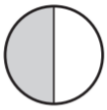